GSOE9210 Engineering Decisions

Problem Set 01

1.

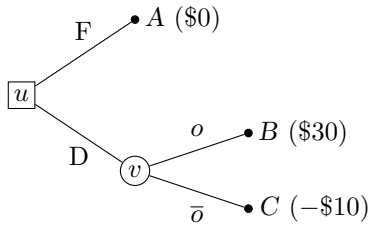

The decision tree of the oil drilling example discussed in lectures is shown below. Values are in units of millions.

   (a) What type of node is u? v? B?
   (b) The root node of this tree is of what type?
   (c) Suppose that the dollar values given don't include the additional cost of extracting oil. If the extraction cost is $5, how should the tree be modified?

   Solution
   (a) u is a decision node; v is a chance node.
   (b) The root node (u) is a decision node.
   (c) The outcome B (drill and find oil) would be reduced by $5 to $25.

2. For the problems below, discussed in lectures, draw decision trees and decision tables.

   (a) The necklace insurance problem.
   Assume that the value of the necklace is $1000 and the annual cost of insurance is $5, and that insurance will reimburse the buyer for the full value of the necklace.
   (b) The football club inventory problem.

   How would you modify the representations above if Alice had two insurance policies to choose from?

   Solution

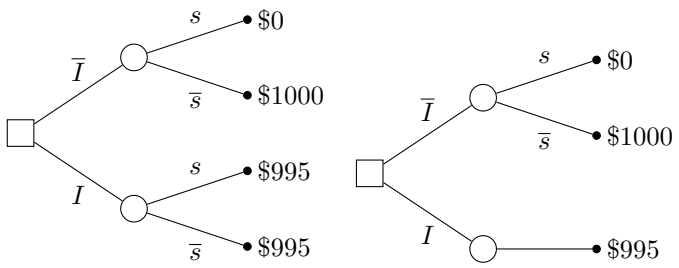

   For the basic insurance problem:

Possible trees for the two insurance policy problem are shown below:

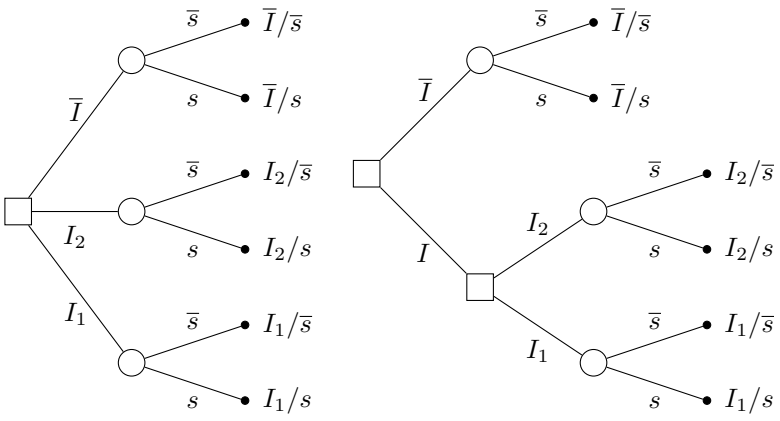

A possible decision tree for the football club problem is shown below:

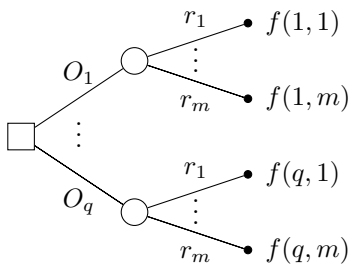

where

$$f(q,m) = \begin{cases} 40m - (500 + 20q) & \text{if } q \geqslant m \\ 40m - (800 + 20q) & \text{if } q < m \end{cases}$$

3. *Sam's dining problem*

   Sam is at about to order a two-course meal at a restaurant. He has the following choices: for the main course he can order either pasta or a salad. After the main course, he will be given the choice of either desert or coffee.

   He is unsure as to whether or not either option for the first course will leave him feeling full.

   For this decision problem identify:

(a) the actions
(b) the possible states

The menu prices are:

Mains	Price
pasta	\$14
salad	\$10

Deserts	Price
desert	\$8
coffee	\$3

Once you've decided on the actions and states, draw a decision tree in which the outcomes are measured by the total cost of the meal.

Solution

(a) Primitive actions: order Pasta (P); order Salad (S); order Desert (D); order Coffee (C).
(b) Possible states: full after main course (f); not full ($\overline{f}$).

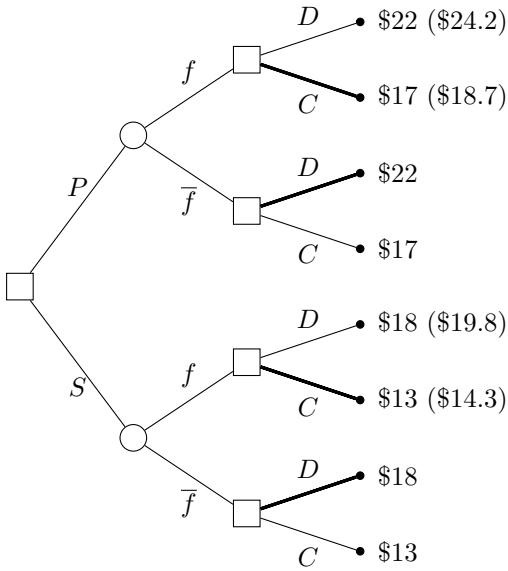

The tree might look as follows:

4. Modify the decision tree for the dining problem above for the case where Sam gives a 10% tip if the main course is filling.

   Solution
   See the parenthesised values in the earlier tree.

5. Suppose that finishing with desert always leaves Sam feeling full. If Sam wants to ensure that he finishes his meal feeling full but wants to minimise the cost of the meal, what should be Sam's 'policy'?

   Hint: Informally, a policy might look like something like: "If I do X, and y happens, then I'll do Z."

   Solution
   Sam's policy to guarantee finishing full for the lowest price:

choose salad; if the main is filling then choose coffee; if the main is not filling then choose desert.

6.* Draw a decision table for Sam's dining problem.

Hint: A decision table must represent a function mapping each pair consisting of an action and a state to a *unique* outcome.